Exercise 11 A.

1): Measure. Give your answer in (a) c.m and mm, (b) cm, (c) mm.

a):

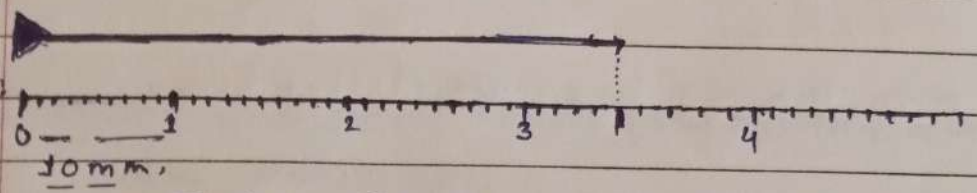

3 c.m. 5 mm. = 3 · 5 cm.

5 mm.

b)

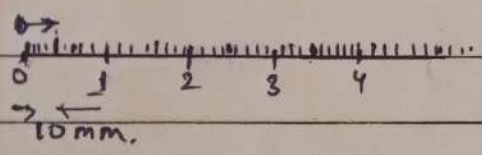

5mm = 0.5 c.m.

c)

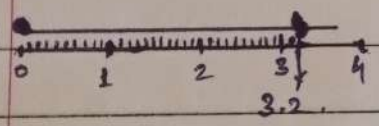

3.2 c.m.

3 · 2 X 10 = 32. mm.

3 c.m. 2 mm.

d):

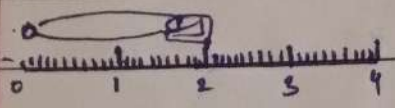

2.cm.

change into m.m.

multiply by 10 2X10 = 20 m.m.

Que2:- Match the following :-

Ans.

38 mm. → 3 c.m. 8 mm.

38 c.m. → 380 mm.

5 mm. → 0.5 cm.

5 c.m. → 50 m.m.