Exercise 9D

1 Which of these nets can be folded to make cubes?

a

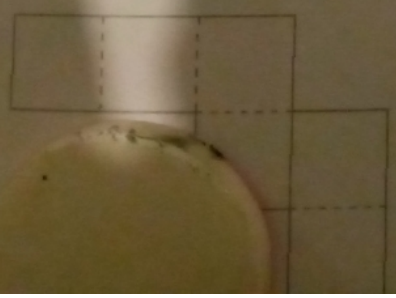

b

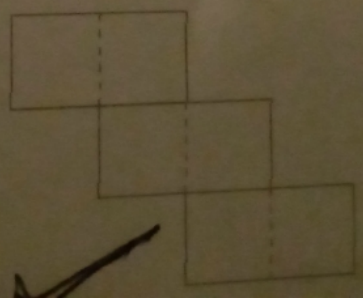

c

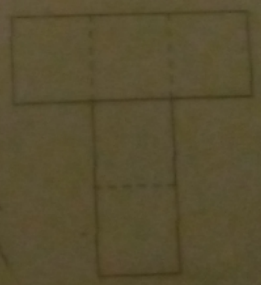

d

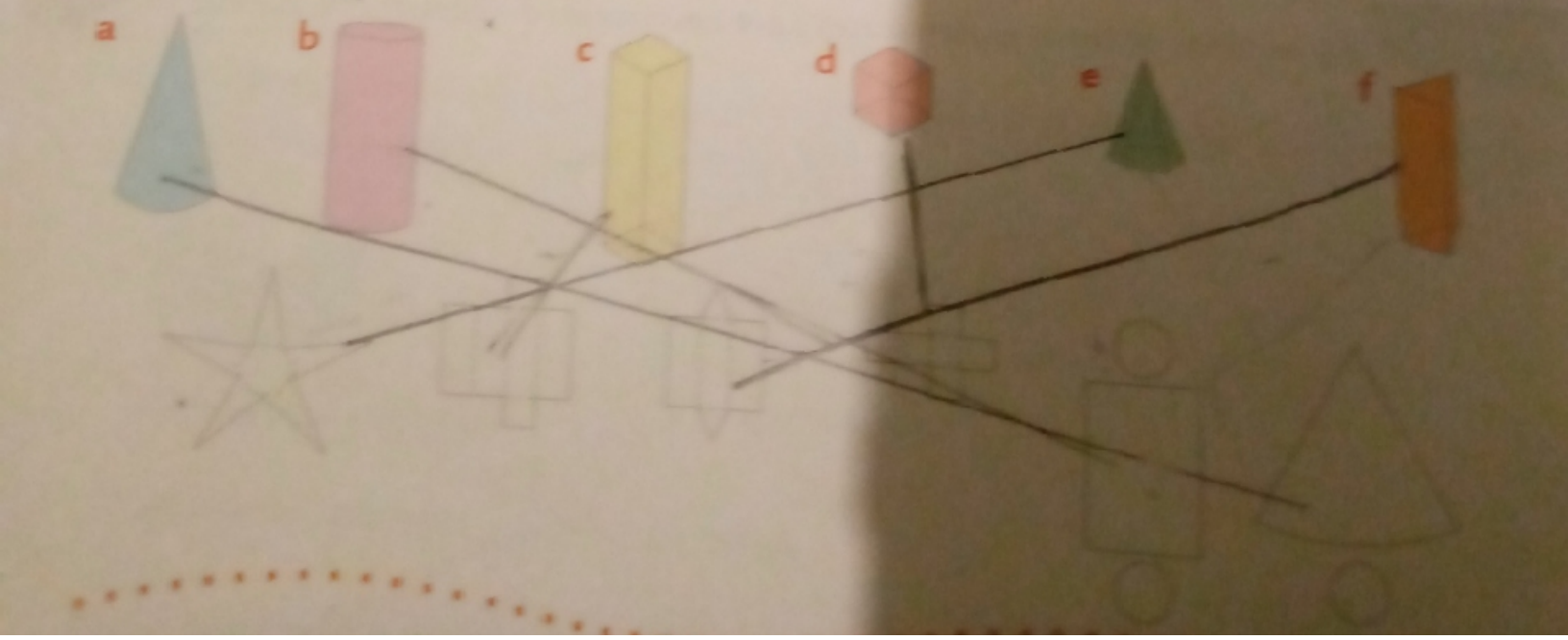

2 Match the shape to its net.